Name: _____

USI. 2d Directions: Match the picture of the land form with its name.

Landforms

Water Related

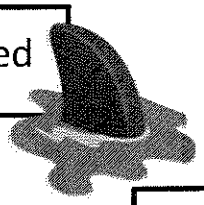

A. Rivers
B. Lakes
C. Gulfs and Bays
D. Tributaries

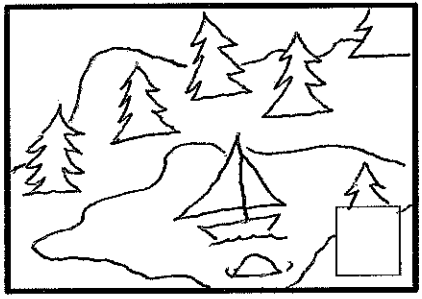

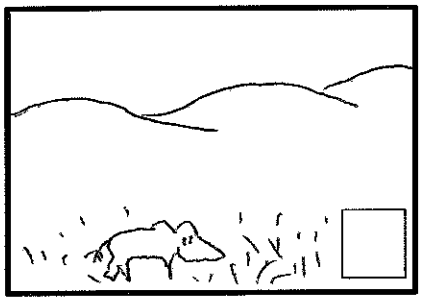

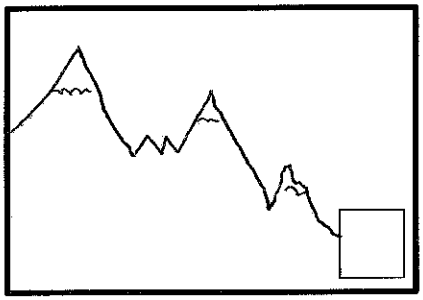

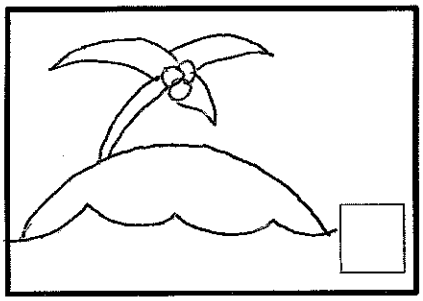

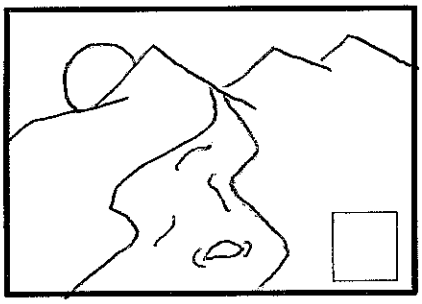

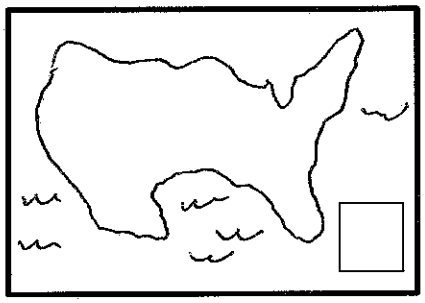

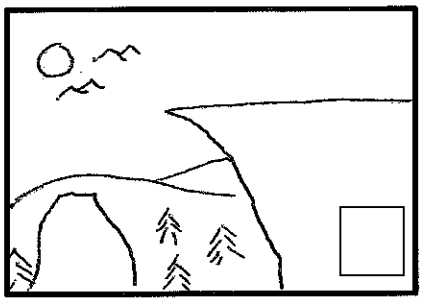

Land Related

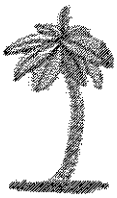

E. Hills
F. Plateaus
G. Islands
H. Peninsulas
I. Plains

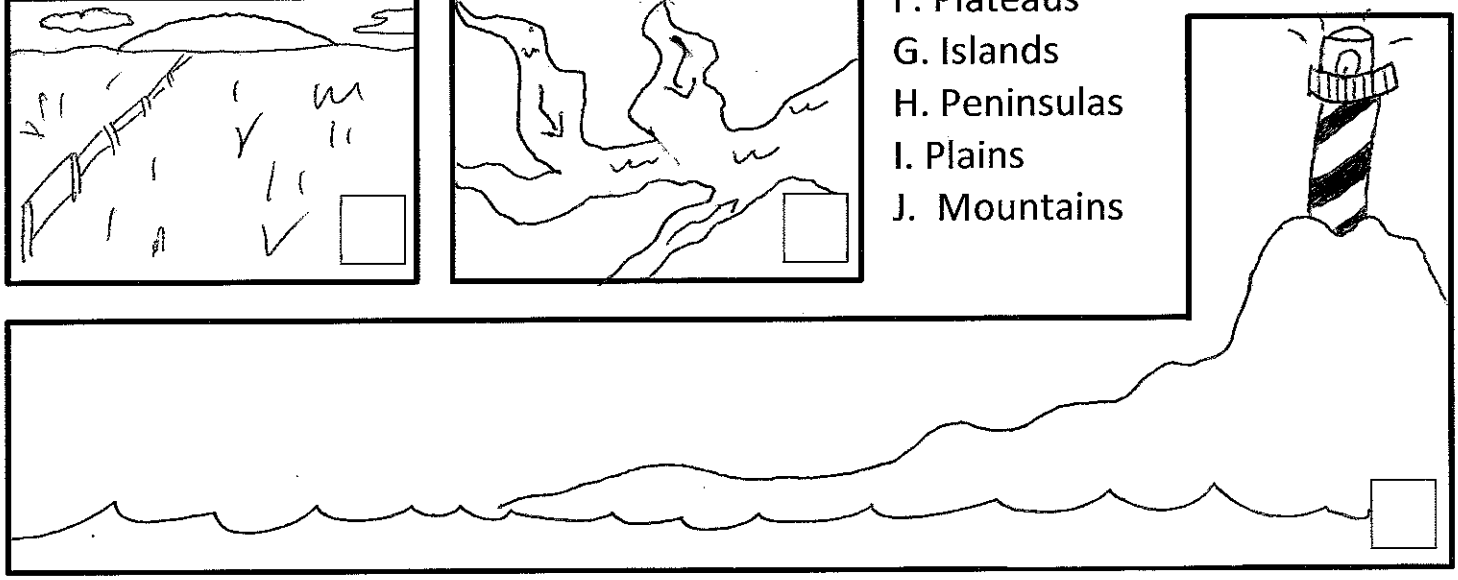

J. Mountains